Name: _____ Date:_____

Ms. Napolitano Activity #: _____

Topic: Inequality

Homework Day 1

Reading, Writing, and Graphing Inequalities

	Inequality	How do you read it?
1	$X \geq 7$	
2	$N < 2$	
3	$Y > 10$	
4	$A \leq 5$	

5 When you are graphing an inequality with < or >, do you use an open circle or closed circle? _____

Graph each inequality below.

6 $x \leq 4$

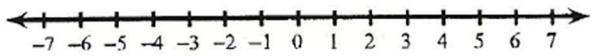

7 $n > -5$

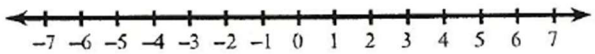

8 $x \geq 0$

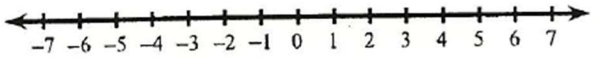

9 $r \leq -1$

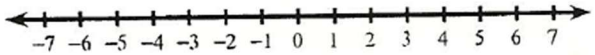

10 $n < 3$

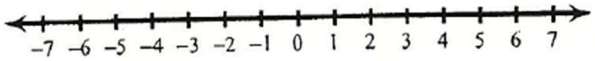

11 $x > 4$

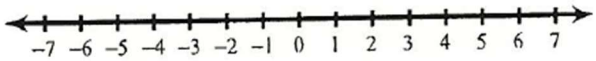

Write an inequality for each graph.

12

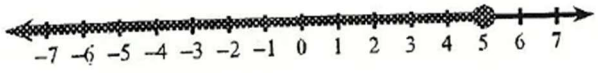

_____

13

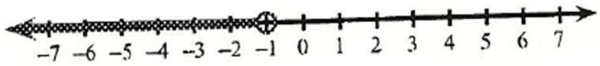

_____